Third Angle Projection Exercise 11

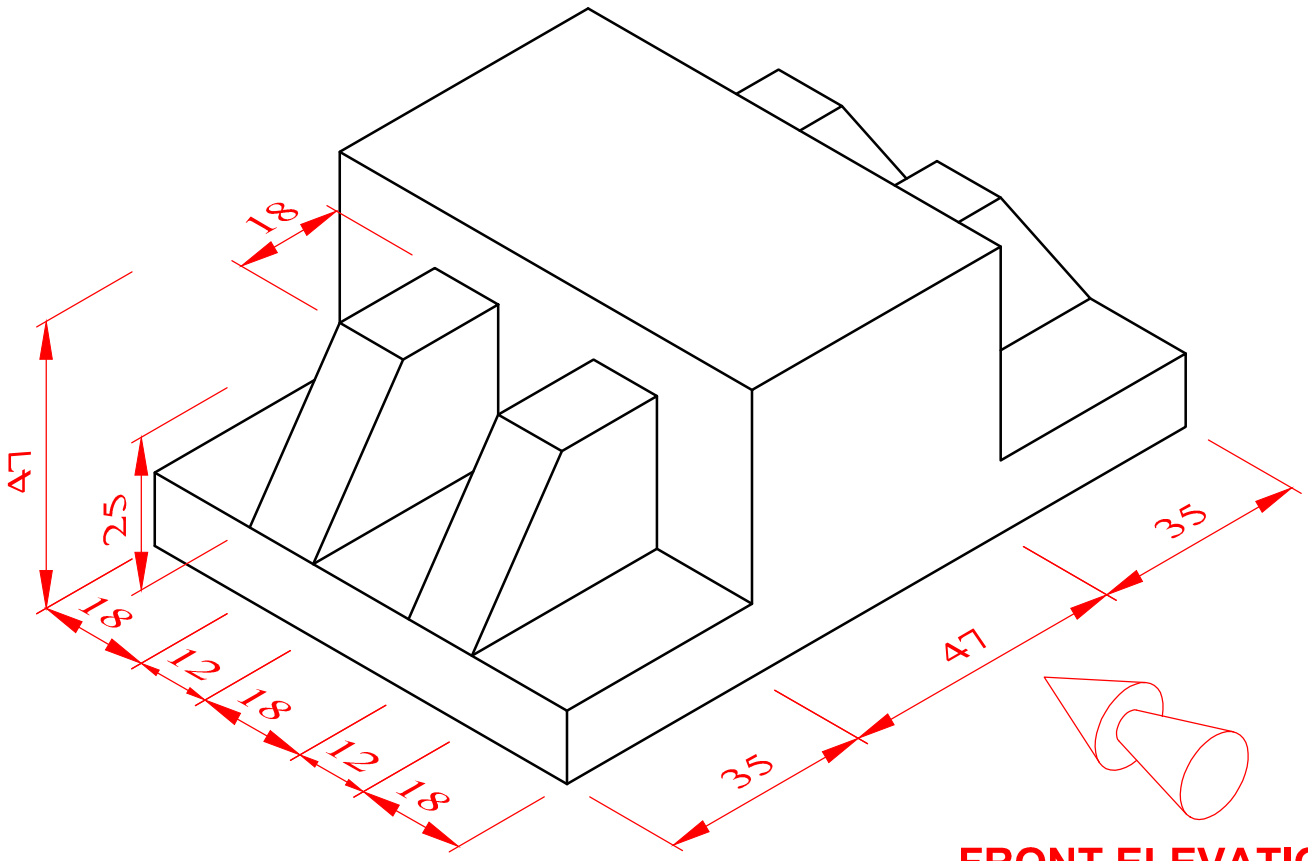

In third angle orthographic projection, draw the:

- **a)** **Front view** from the direction of the arrow shown,
- **b)** **End view** and
- **c)** **Plan**
- **d)** **Third Angle** symbol

FRONT ELEVATION

If you have difficulty placing the views and spacing them neatly, you can use the starter sheet provided to help you. As you improve, try completing the drawing without the use of the starter sheet.

To help you visualize the object better you can visit: https://youtu.be/yTroynS173w for a video of the object rotating in space.

Third Angle Projection Exercise 11 - STARTER SHEET

PLAN

END VIEW

FRONT VIEW

pg 2 NAME: _____ CLASS: _____ DATE: __/__/__ www.graphicalcommunication.com

Third Angle Projection Exercise 11 - ANSWER

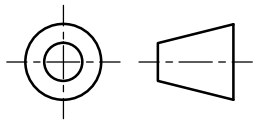

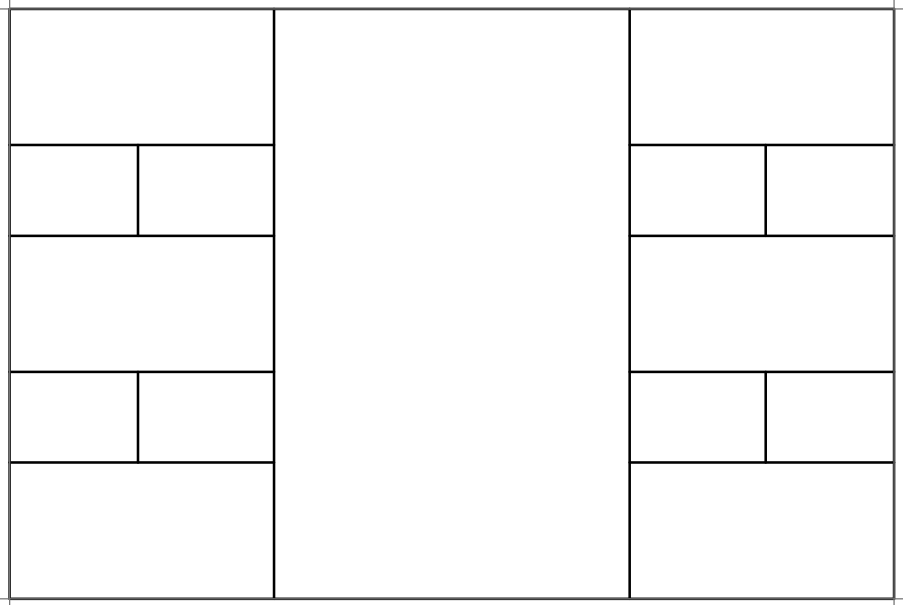

PLAN

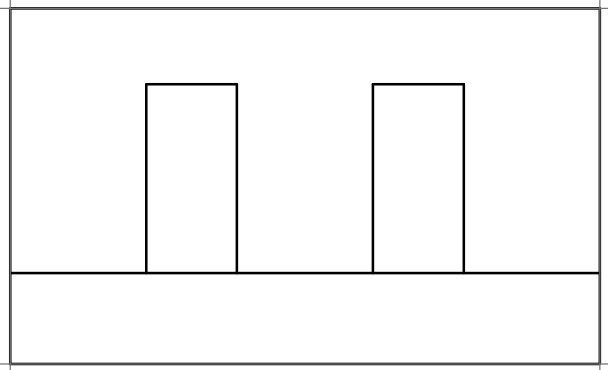

END VIEW

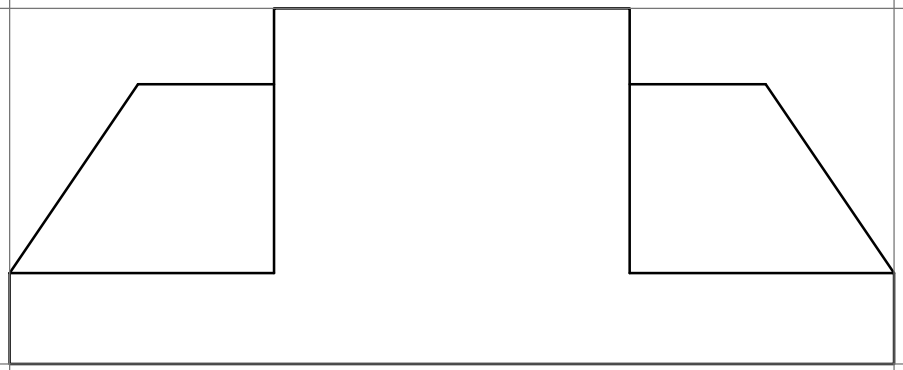

FRONT VIEW

www.graphicalcommunication.com