Orthographic Projection Hidden Lines Exercise 3

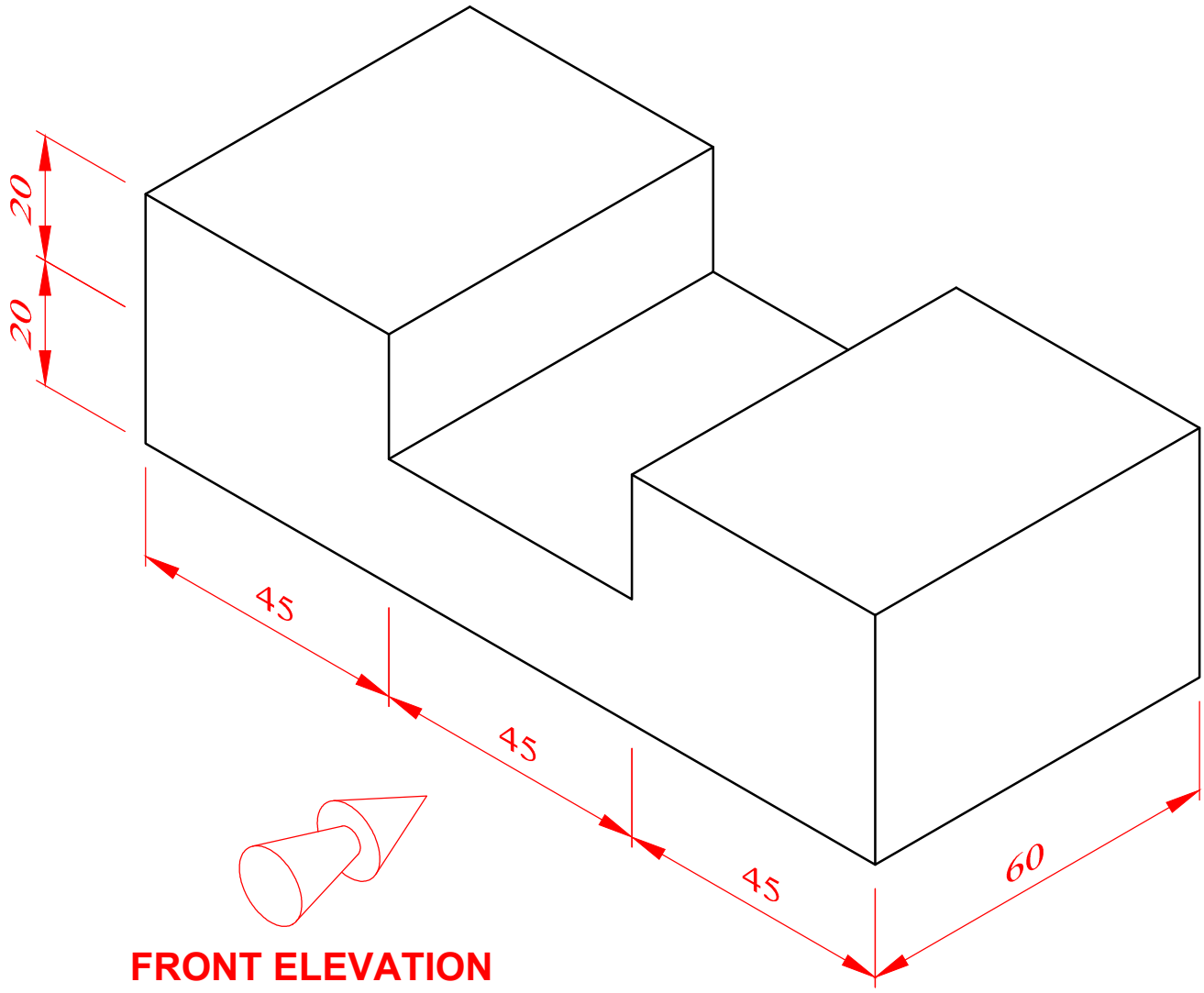

In first angle orthographic projection, draw the:

a) **Front view** from the direction of the arrow shown,
b) **End view**
c) **Plan**
d) **First Angle** symbol

If you have difficulty placing the views and spacing them neatly, you can use the starter sheet provided to help you. As you improve, try completing the drawing without the use of the starter sheet.

To help you visualize the object better you can visit: https://youtu.be/taqdGM-jCqQ for a video of the object rotating in space.

Orthographic Projection Hidden Lines Exercise 3 - STARTER SHEET

END VIEW

FRONT VIEW

PLAN

pg 2 NAME: _____ CLASS: _____ DATE: __/__/__ www.graphicalcommunication.com

Orthographic Projection Hidden Lines Exercise 3 - ANSWER

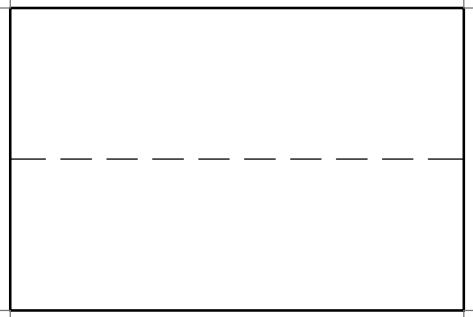

END VIEW

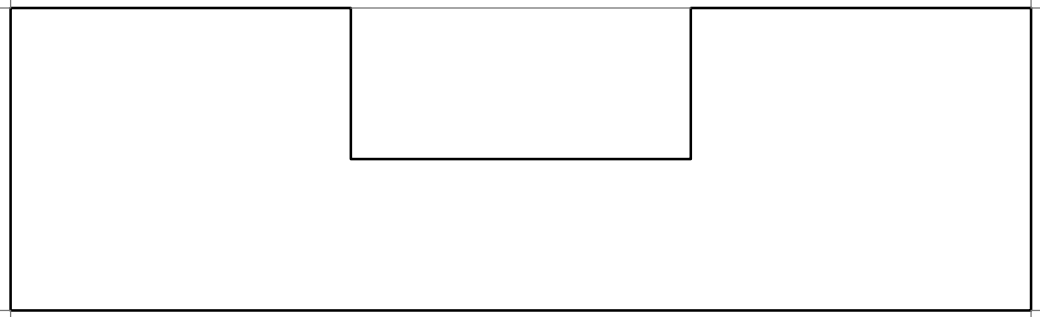

FRONT VIEW

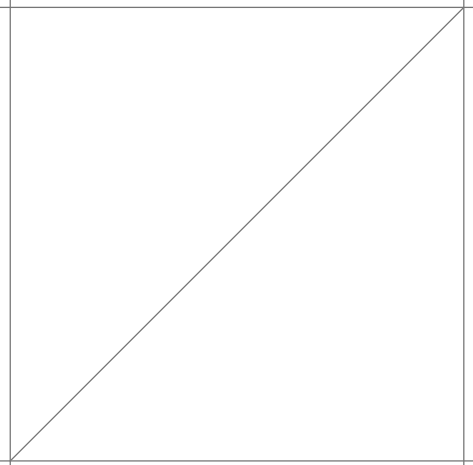

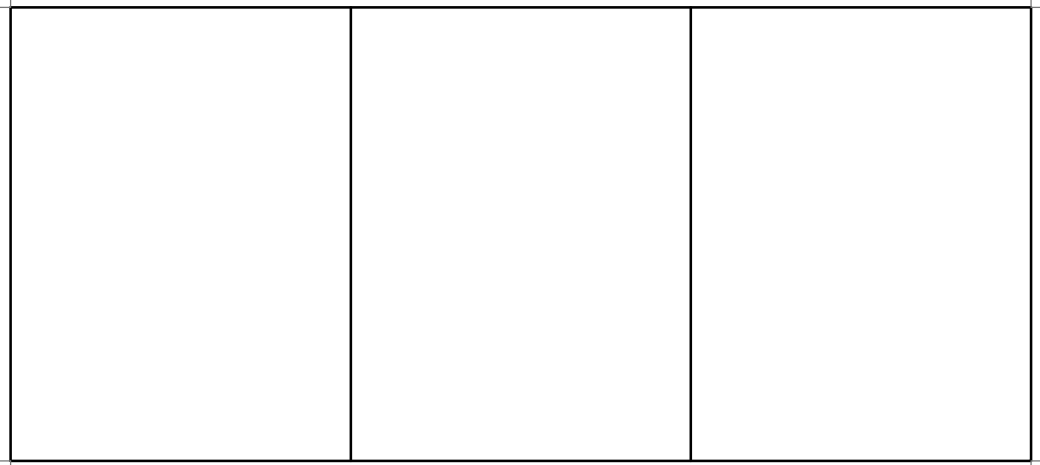

PLAN

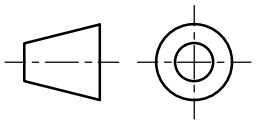

www.graphicalcommunication.com