Orthographic Projection Hidden Lines Exercise 10

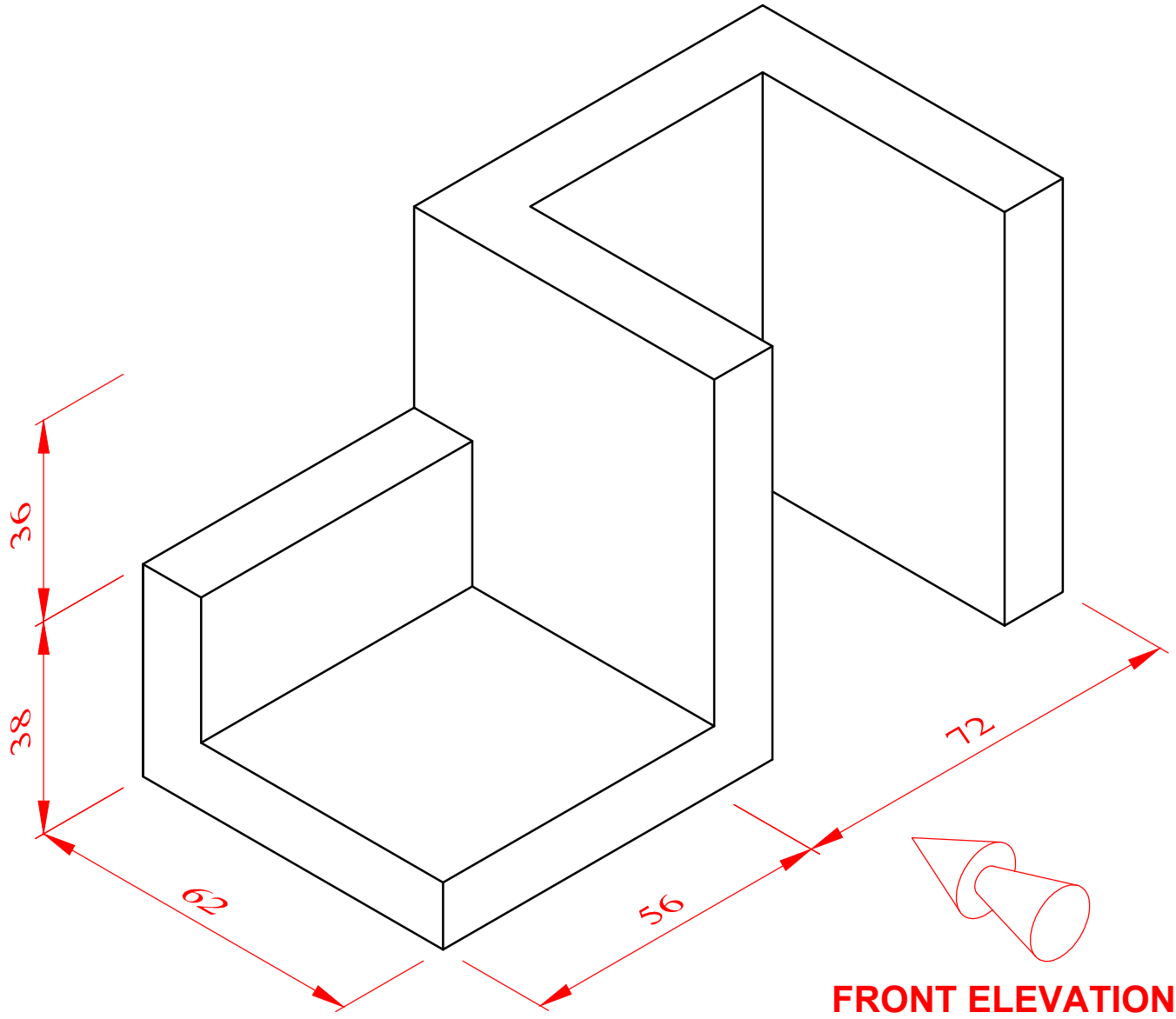

In first angle orthographic projection, draw the:

a) **Front view** from the direction of the arrow shown,
b) **End view**
c) **Plan**
d) **First Angle** symbol

Material Thickness: 12mm

If you have difficulty placing the views and spacing them neatly, you can use the starter sheet provided to help you. As you improve, try completing the drawing without the use of the starter sheet.

To help you visualize the object better you can visit: https://youtu.be/mAyfqoWYg1M for a video of the object rotating in space.

Orthographic Projection Hidden Lines Exercise 10 - STARTER SHEET

	FRONT VIEW		END VIEW	
	PLAN		_ - _ _ - _ _ _ - _ _ - _	

pg 2 NAME: _____ CLASS: _____ DATE: __/__/__ www.graphicalcommunication.com

Orthographic Projection Hidden Lines Exercise 10 - ANSWER

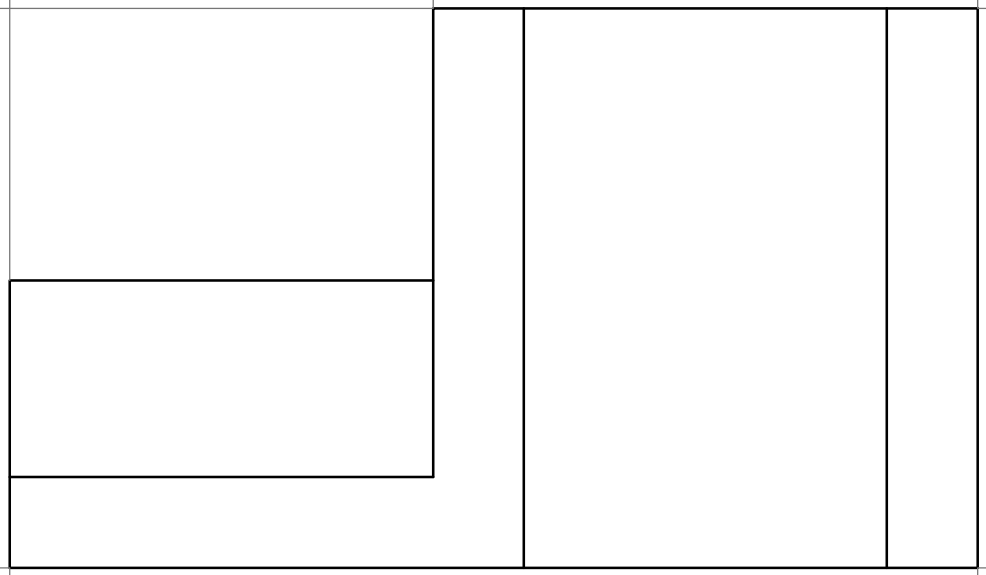

FRONT VIEW

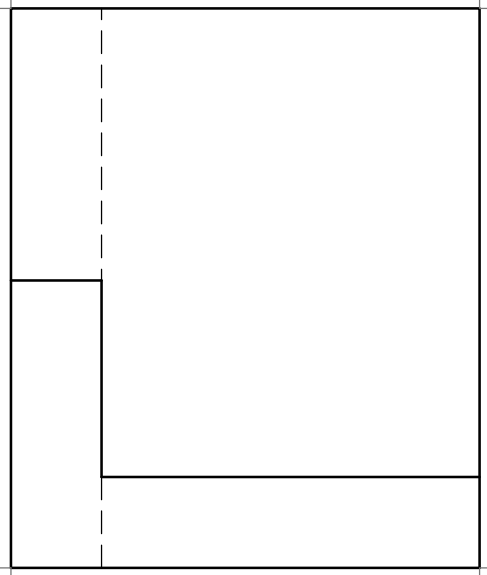

END VIEW

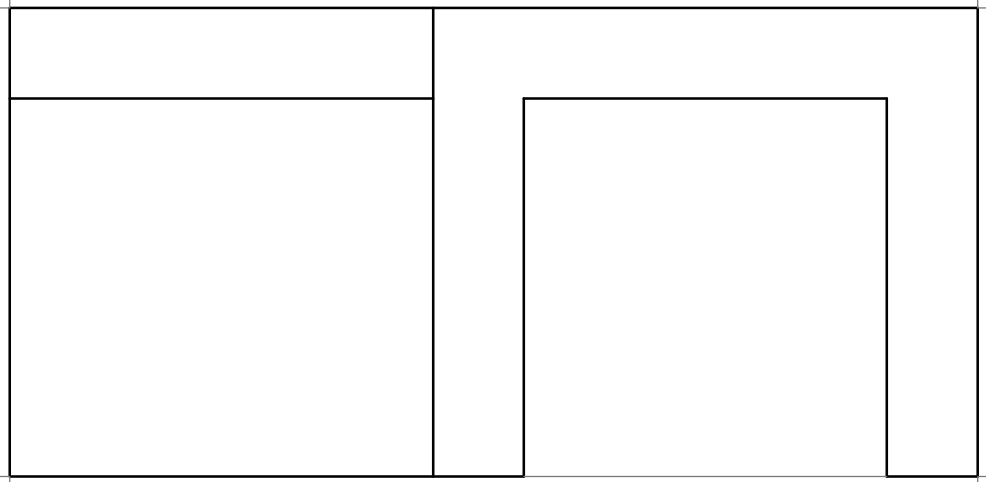

PLAN

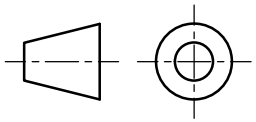

www.graphicalcommunication.com