Orthographic Projection Exercise 12

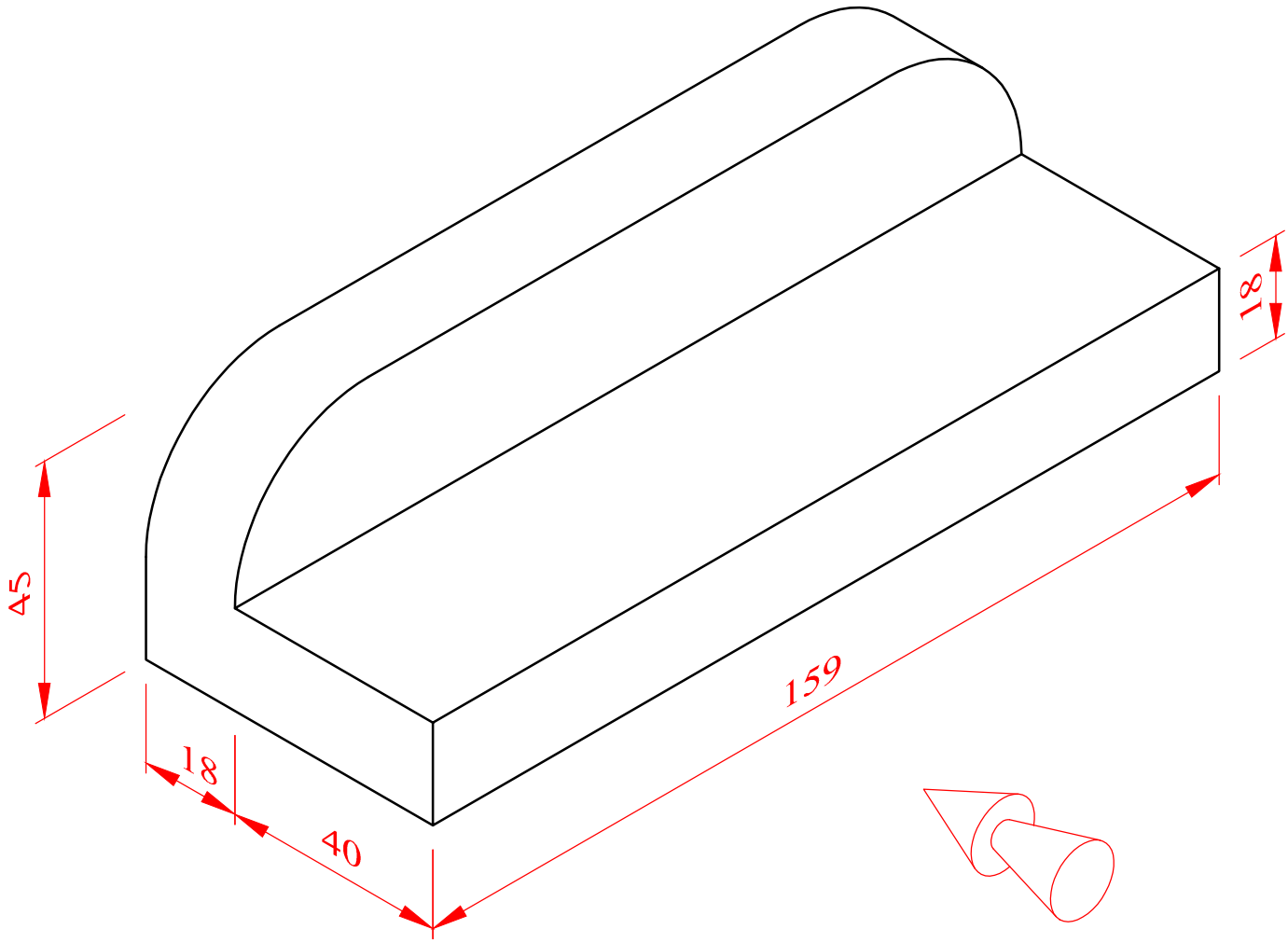

In orthographic projection, draw the:

a) **Front view** from the direction of the arrow shown,
b) **End view**
c) **Plan**
d) **Frist Angle** symbol

FRONT ELEVATION

If you have difficulty placing the views and spacing them neatly, you can use the starter sheet provided to help you. As you improve, try completing the drawing without the use of the starter sheet.

To help you visualize the object better you can visit: https://youtu.be/OUcwIUSfJhI for a video of the object rotating in space.

Orthographic Projection Exercise 12 - STARTER SHEET

FRONT VIEW

END VIEW

PLAN

pg 2 NAME: _____ CLASS: _____ DATE: __/__/__ www.graphicalcommunication.com

Orthographic Projection Exercise 12 - ANSWER

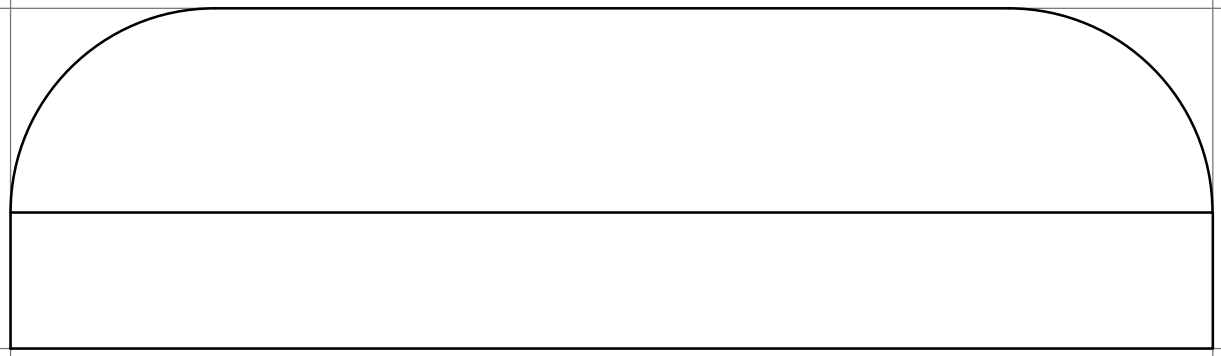

FRONT VIEW

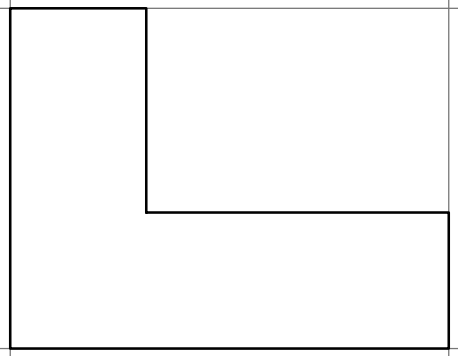

END VIEW

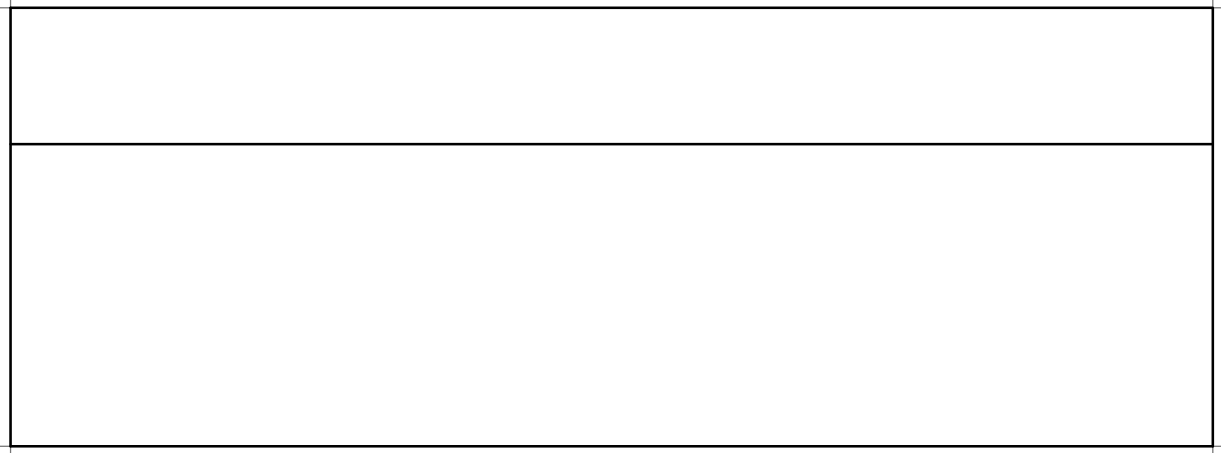

PLAN

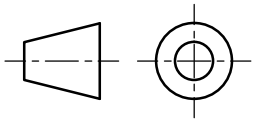

www.graphicalcommunication.com